1. Write the number that comes after 6.

2.

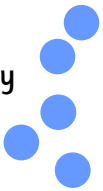

How many circles?

3. 2 + 3 =

4. 2 + ☐ = 9

5. Draw a square.

6. Which line is the longest?

a

b

c

7. 4 + 6 =

8. 2 + ☐ = 10

9. Is this correct?
3 < 7

10. Write the missing numbers.

6, 7, ☐, 9, ☐

1. 5 + ☐ = 16

2. Write the missing numbers.

20, 25, ☐, 35, ☐

3.

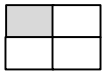

How much is shaded?

4. 16 – ☐ = 8

5. 2 cats have ☐ legs.

6. 15 – 1 =

7. $\frac{1}{2}$ of 8 =

8. 3 + 3 + 3 =

9. 10 less than 90 =

10. Ted had 9 chocolates and ate 3. How many were left?

19 + 2 =

12. 11 + ☐ = 20

1.

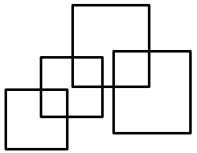

How many squares can you count?

2. 8 + 8 + ☐ = 24

3. 535 = 500 + ☐ + 5

4. (5 x 5) + 7 =

5. What is the next number?
23, 27, 31, 35, ☐

6. 4 x ☐ = 28

7. Write < or >

78 ☐ 54

8. What is the biggest number you can make from these digits?
7, 1, 9

9. I think of a number, I add 8 to that number. My answer is 14. What number did I think of?

10. How many minutes are there in one hour?

11. 24 ÷ 6 =

1. How many faces does a cuboid have?

2. 98 x 10 = ☐

3. Which is the odd number?
311 342 368 304

4. 12 + 19 + 22 =

5. $\frac{1}{2}$ of 72 =

6. What is the value of 8 in 7682?

7. Round 228 to the nearest 100.

8. What are the next two numbers?
19, 24, 29, 34, ☐, ☐

9. What is the largest number you can make from 3, 6, 4 and 0?

10. How many minutes are there in three hours?

11. I think of a number, I subtract 17 from that number. My answer is 48. What number did I think of?

12. Write $\frac{3}{4}$ as a decimal.

13.

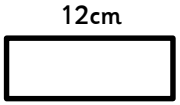

Work out the perimeter.

1. Write 28 minutes to 4 in the morning in the 24 hour clock.

2. What is the difference between 35 and 72?

3. Find the mean of 13, 11 and 12.

4. What is the product of 7 and 4?

5. Multiply 93 by 100.

6. What is 5^2?

7. What is the total of 6.2 and 5.9?

8. Write $\frac{13}{100}$ as a decimal.

9. I think of a number, I multiply it by 9 and then subtract 7. My answer is 74. What number did I think of?

10. What number is halfway between 16 and 17?

11. Round 5.7 to the nearest whole number.

12. How many vertices are there on a cuboid?

13.

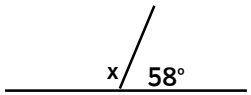

What size is angle x?

1. 12^2 =

2. Put these in order, starting with the smallest.

21% 0.3 $\frac{19}{100}$

3.

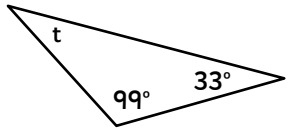

What is the size of angle t?

4. 10% of 68 =

5. The temperature is –2°C. It rises 5°C. What is the new temperature?

6. $5^2 + 7^2$ =

7. 9.73 x 1000 =

8. 4 x ☐ x 6 = 216

9. (7 x 8) + (7 x 6) =

10. What are the next two numbers?
29, 20, 11, 2, ☐, ☐

11. Put these numbers in order, largest first.
2.7, 2.02, 2.654

12. Write $\frac{7}{10}$ as a decimal.

13. 0.7 x 6 =

14. 13 + 0.7 + 6.5 =

15. 9.1 – 4.4 =

CLASSROOM Secrets
© Classroom Secrets Limited 2015

1. Write the number that comes after 6. 7

2. How many circles? 5

3. 2 + 3 = 5

4. 2 + 7 = 9

5. Draw a square.

6. Which line is the longest?

a

b

c

7. 4 + 6 = 10

8. 2 + 8 = 10

9. Is this correct?
3 < 7 yes

10. Write the missing numbers.

6, 7, 8, 9, 10

1. 5 + 11 = 16

2. Write the missing numbers.

20, 25, 30, 35, 40

3. How much is shaded?

$\frac{1}{4}$

4. 16 – 8 = 8

5. 2 cats have 8 legs.

6. 15 – 1 = 14

7. $\frac{1}{2}$ of 8 = 4

8. 3 + 3 + 3 = 9

9. 10 less than 90 = 80

10. Ted had 9 chocolates and ate 3. How many were left? 6

19 + 2 = 21

12. 11 + 9 = 20

1. How many squares can you count? 7

2. 8 + 8 + 8 = 24

3. 535 = 500 + 30 + 5

4. (5 x 5) + 7 = 32

5. What is the next number?
23, 27, 31, 35, 39

6. 4 x 7 = 28

7. Write < or >

78 > 54

8. What is the biggest number you can make from these digits?
7, 1, 9 971

9. I think of a number, I add 8 to that number. My answer is 14. What number did I think of? 6

10. How many minutes are there in one hour? 60

11. 24 ÷ 6 = 4

1. How many faces does a cuboid have? 6

2. 98 x 10 = 980

3. Which is the odd number?
311 342 368 304

4. 12 + 19 + 22 = 53

5. $\frac{1}{2}$ of 72 = 36

6. What is the value of 8 in 7682? 80

7. Round 228 to the nearest 100. 200

8. What are the next two numbers?
19, 24, 29, 34, 39, 44

9. What is the largest number you can make from 3, 6, 4 and 0? 6430

10. How many minutes are there in three hours? 180

11. I think of a number, I subtract 17 from that number. My answer is 48. What number did I think of? 65

12. Write $\frac{3}{4}$ as a decimal. 0.75

13. Work out the perimeter. 34cm

12cm

5cm

1. Write 28 minutes to 4 in the morning in the 24 hour clock. 03:32

2. What is the difference between 35 and 72? 37

3. Find the mean of 13, 11 and 12. 12

4. What is the product of 7 and 4? 28

5. Multiply 93 by 100. 9300

6. What is 5^2? 25

7. What is the total of 6.2 and 5.9? 12.1

8. Write $\frac{13}{100}$ as a decimal. 0.13

9. I think of a number, I multiply it by 9 and then subtract 7. My answer is 74. What number did I think of? 9

10. What number is halfway between 16 and 17? 16.5

11. Round 5.7 to the nearest whole number. 6

12. How many vertices are there on a cuboid? 8

13. What size is angle x? 122°

x 58°

1. 12^2 = 144

2. Put these in order, starting with the smallest.

$\frac{19}{100}$ 21% 0.3

3. What is the size of angle t? 48°

t 99° 33°

4. 10% of 68 = 6.8

5. The temperature is –2°C. It rises 5°C. What is the new temperature? 3°C

6. $5^2 + 7^2$ = 74

7. 9.73 x 1000 = 9730

8. 4 x 9 x 6 = 216

9. (7 x 8) + (7 x 6) = 98

10. What are the next two numbers?
29, 20, 11, 2, –7, –16

11. Put these numbers in order, largest first.
2.7, 2.654, 2.02

12. Write $\frac{7}{10}$ as a decimal. 0.7

13. 0.7 x 6 = 4.2

14. 13 + 0.7 + 6.5 = 20.2

15. 9.1 – 4.4 = 4.7

CLASSROOM Secrets
© Classroom Secrets Limited 2015
classroomsecrets.com ANSWERS
Mixed Mental Maths EMW – Pack 4 – Worksheet 1

1. 1 more than 2 is ☐

2. 9 – 7 =

3. 1 less than 10 is ☐

4. Write the missing numbers.
15, 16, ☐, 18, ☐

5. 2 + ☐ = 10

6. Count on in 5's
15, 20, 25, ☐, ☐

7. 1 + 4 + 1 =

8. 10 more than 75 is ☐

9.

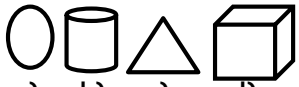

Which is an oval?

a) b) c) d)

10. ☐

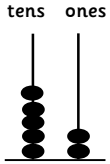

1. 12 – ☐ = 9

2. James has 9 buttons. He gives 4 to Brad. How many buttons does he have now?

3. 4 cats have ☐ legs

4.

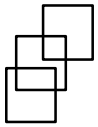

There are ☐ squares.

5. Choose 2 numbers that add up to 4.
2 1 2 4

6. 0 + 5 =

7. 31 – 1 =

8. ☐

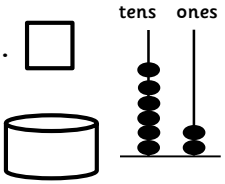

9. A cylinder has ☐ faces.

10. 49 + ☐ = 59

11. 14 + 11 =

1. What is the next number? 60, 70, 80,

2. ☐

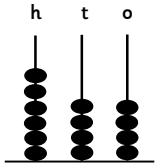

3.

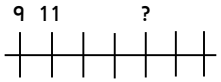

4. What is the sum of 8, 7 and 9?

5. Take 1 from 500.

6.

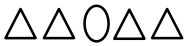

Draw the next shape.

7. Which is the greatest number?
74, 82, 19, 75,

8. Which number does not belong?
5, 10, 15, 20, 23

9. Does 10 x 2 have the same value as 2 x 10?

10. How many tens are in 90?

11. 4 + 4 + 4 = 4 x ☐

12. How many days are there in 1 month?

1.

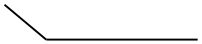

Is this angle obtuse, acute or a right-angle?

2. Subtract 12 from eight nines.

3. 42 ÷ 7 =

4.

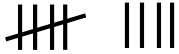

What number does this tally show?

5. What are the factors of 24?

6. What is half of £7?

7. Round 54 to the nearest 10.

8. Continue this sequence
$2\frac{1}{2}$, $3\frac{1}{2}$, $4\frac{1}{2}$, ☐, ☐

9. Write the operation to make this calculation correct.
81 ☐ 9 = 9

10. What is 100 less than 6008?

11. Which unit should you use to measure the length of a field?

12. What needs to be added to 543 to make 600?

13. Write 1.25 as a fraction?

1. What number is halfway between 2800 and 4000?

2. Rewrite $\frac{5}{10}$ in its lowest terms.

3. What fraction of an hour is 1 minute?

4. 10% of 70 =

5. 0.9 + 0.007 + 3.08 =

6. Put these numbers in order, largest first.
6.302 6.32 6.032 6.4

7. Complete the sequence.
4.7, 4.9, 5.1, ☐, ☐

8. Which is the odd one out?
205 501 307 108 893

9. What is the value of n?
16 + n = 45

10. Double 29.

11. Estimate 367 + 504

12. What is the tenth month of the year?

13. (6 x 7) + (12 x 2) =

14. The Council raised £4309 in 2013 and £2131 in 2014. How much did they raise in total?

1. What is the average of 3.5 and 5.9?

2. $11^2 = 27 +$ ☐

3. x = 3, y = 5
5y + 4x =

4. 25% of 90

5. What is $\frac{1}{2}$ of $\frac{1}{8}$?

6. 8^3 =

7. What number is halfway between –11 and 3?

8. Write this number in words 20,064

9. 712 ÷ 2 =

10. Complete the sequence.
4.9, 4.95, 5, ☐, ☐

11. Put these numbers in order, largest first.
7.67 7.13 7.4

12. Eddie starts school 8:30am and finishes school at quarter past three. How long is the school day?

13. How many months are there in two decades?

14. Insert <, > or =
0.031 ☐ 0.09

CLASSROOM Secrets
© Classroom Secrets Limited 2015

1. 1 more than 2 is 3

2. 9 – 7 = 2

3. 1 less than 10 is 9

4. Write the missing numbers.
15, 16, 17, 18, 19

5. 2 + 8 = 10

6. Count on in 5's
15, 20, 25, 30, 35

7. 1 + 4 + 1 = 6

8. 10 more than 75 is 85

9.

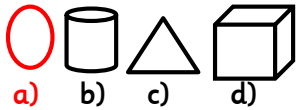

Which is an oval?

10. 52

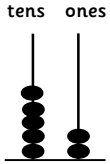

1. 12 – 3 = 9

2. James has 9 buttons. He gives 4 to Brad. How many buttons does he have now? 5

3. 4 cats have 16 legs

4.

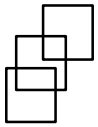

There are 4 squares.

5. Choose 2 numbers that add up to 4. 2 + 2
2 1 2 4

6. 0 + 5 = 5

7. 31 – 1 = 30

8. 62

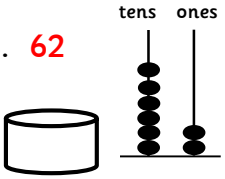

9. A cylinder has 3 faces.

10. 49 + 10 = 59

11. 14 + 11 = 25

1. What is the next number? 60, 70, 80, 90

2. 644

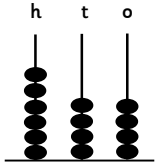

3.

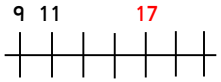

4. What is the sum of 8, 7 and 9? 24

5. Take 1 from 500. 499

6.

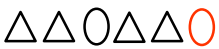

Draw the next shape.

7. Which is the greatest number?
74, 82, 19, 75, 82

8. Which number does not belong?
5, 10, 15, 20, 23 23

9. Does 10 x 2 have the same value as 2 x 10? yes

10. How many tens are in 90? 9

11. 4 + 4 + 4 = 4 x 3

12. How many days are there in 1 month?
28, 30 or 31

1.

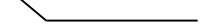

Is this angle obtuse, acute or a right-angle?
obtuse

2. Subtract 12 from eight nines. 60

3. 42 ÷ 7 = 6

4.

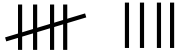

What number does this tally show? 9

5. What are the factors of 24? 1, 24, 2, 12, 8, 3, 6, 4

6. What is half of £7?
£3.50

7. Round 54 to the nearest 10. 50

8. Continue this sequence
$2\frac{1}{2}$, $3\frac{1}{2}$, $4\frac{1}{2}$, $5\frac{1}{2}$, $6\frac{1}{2}$

9. Write the operation to make this calculation correct.
81 ÷ 9 = 9

10. What is 100 less than 6008? 5908

11. Which unit should you use to measure the length of a field? metres

12. What needs to be added to 543 to make 600? 57

13. Write 1.25 as a fraction? $1\frac{1}{4}$

1. What number is halfway between 2800 and 4000? 3400

2. Rewrite $\frac{5}{10}$ in its lowest terms. $\frac{1}{2}$

3. What fraction of an hour is 1 minute? $\frac{1}{60}$

4. 10% of 70 = 7

5. 0.9 + 0.007 + 3.08 = 3.987

6. Put these numbers in order, largest first.
6.4 6.32 6.302 6.032

7. Complete the sequence.
4.7, 4.9, 5.1, 5.3, 5.5

8. Which is the odd one out?
205 501 307 108 893

9. What is the value of n?
16 + n = 45 n = 29

10. Double 29. 58

11. Estimate 367 + 504
870

12. What is the tenth month of the year?
October

13. (6 x 7) + (12 x 2) =
66

14. The Council raised £4309 in 2013 and £2131 in 2014. How much did they raise in total?
£6440

1. What is the average of 3.5 and 5.9? 4.7

2. $11^2 = 27 + 94$

3. x = 3, y = 5
5y + 4x = 37

4. 25% of 90 22.5

5. What is $\frac{1}{2}$ of $\frac{1}{8}$? $\frac{1}{16}$

6. $8^3 = 512$

7. What number is halfway between –11 and 3? –4

8. Write this number in words 20,064 twenty thousand and sixty-four

9. 712 ÷ 2 = 356

10. Complete the sequence.
4.9, 4.95, 5, 5.05, 5.1

11. Put these numbers in order, largest first.
7.67, 7.4, 7.13

12. Eddie starts school 8:30am and finishes school at quarter past three. How long is the school day? 6 hours and 45 minutes

13. How many months are there in two decades? 240

14. Insert <, > or =
0.031 < 0.09

CLASSROOM Secrets
© Classroom Secrets Limited 2015
classroomsecrets.com ANSWERS
Mixed Mental Maths EMW – Pack 4 – Worksheet 2

1. 2 more than 9 is ☐

2. 2 : 00 is 2 o'clock
5 o'clock is ☐ :

3. 0 + ☐ = 3

4.

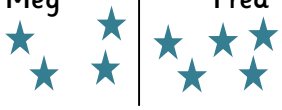

Who has more?
Meg Fred

5. 3 4 5 ? 7 8 9

6. 8 – ☐ = 4

7. 3 + ☐ = 13

8. 2 + 1 + 5 =

9. Count on in 2s
6, 8, 10, ☐, ☐

10. Ten more than 43 is ☐

11. 15 + 4 =

12. Take 100 from 900.

1. 14 take away 3

2. 4 tens =

3. 10 more than 90 is ☐

4. A circle has ☐ sides.

5. 15 – 2 = ☐ tens and ☐ ones.

6. ☐ – 8 = 12

7. 5 + 5 + ☐ = 15

8. Which is the greatest?
78, 99, 67, 87

9. 40 = 10 + 10 + ☐

10. A tube of gravy is a ☐
(cube, cylinder, cuboid)

11. 14 ☐ 18
greater than >
less than <

12. 9 + 9 =

1. Is this a right angle?

2. What is the total?
6ml + 8ml + 11ml + 9ml

3. Jamie bought 2 chocolate bars. They were 31p each. How much did they cost altogether?

4. What will the date be 1 week after the 17th of January?

5. 30 ÷ 10 =

6. What is half of 100?

7. Freya ate $\frac{1}{4}$ of a bag of crisps. What fraction was left?

8. Write a number between 70 and 90 that is nearer to 90.

9. 40 ÷ 5 =

10. What is 30 more than 70?

11. What shape is this?

12. What is the next even number after 33?

1. How many right angles are there in a trapezoid?

2. A television programme starts at 5:05pm and finishes at 5:35pm. How long does the programme last?

3. 96 ÷ 8 =

4. 6 x 9 =

5. What is the product of 4 and 11?

6. 170 ÷ 10 =

7. Maisie was born in 1999. How old was she in 2008?

8. Round this fraction to the nearest whole number.
$24\frac{3}{4}$

9. How many millilitres are there in a quarter of a litre?

10. $\frac{9}{10} - \frac{3}{10} =$

11. 40 – 31 = ☐ ÷ 3

12. Which two numbers make 600?
352 258 248 354

13. How many tenths are in 7.9?

14. 90 – 9.0 =

15. 12 x 12 =

1. Is this an isosceles, equilateral or scalene triangle?

2. Reduce fifty-six thousand by eight thousand.

3. What fraction of a year is 1 day?

4. Jenny leaves the supermarket at 19:43. She was there for 37 minutes. What time did she arrive?

5. 703cm = ☐ m

6. Jamie bought a large chocolate bar for £2.78. He paid with a £5 note. How much change did he receive?

7. Imagine a 100 number square. What number is 2 squares to the right of 78?

8. $\frac{6}{10}$ kg = ☐ g

9. What is the total of the even numbers?
44 86 49 37

10. 230 + ☐ = 1000

11. (424 – 305) – 42 =

12. 70 ÷ 2 = ☐ + 15

1. Claire bought five footballs at £1.56 each. How much did she spend? Calculate her change from £20.

2. Perdita cut four 18.9cm lengths from a roll of 90cm ribbon. How much was left?

3. Round $12\frac{7}{12}$ to the nearest whole number.

4. $\frac{2}{5}$ of £135 =

5. Write the next three numbers in the sequence.
$3\frac{4}{5}$, $4\frac{1}{5}$, $4\frac{3}{5}$,

6. Parrie is facing north. She turns anti-clockwise 135°. What direction is she facing now?

7. What is the sum of the odd numbers between 13 and 22?

8. 0.6 of 20 =

9. I think of a number. I multiply it by 2, divide it by 4 and then add 3.7. My answer is 12. What number did I think of?

10. Which number is 326 less than 2775?

11. 81 ÷ 3 = half of ☐

CLASSROOM Secrets
© Classroom Secrets Limited 2015

1. 2 more than 9 is 11

2. 2 : 00 is 2 o'clock

5 o'clock is 5 : 00

3. 0 + 3 = 3

4.

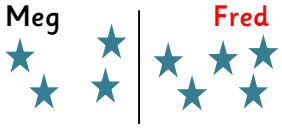

Who has more?

Meg Fred

5. 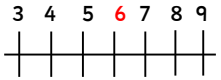

6. 8 – 4 = 4

7. 3 + 10 = 13

8. 2 + 1 + 5 = 8

9. Count on in 2s

6, 8, 10, 12, 14

10. Ten more than 43 is 53

11. 15 + 4 = 19

12. Take 100 from 900. 800

1. 14 take away 3 11

2. 4 tens = 40

3. 10 more than 90 is 100

4. A circle has 1 sides.

5. 15 – 2 = 1 tens and 3 ones.

6. 20 – 8 = 12

7. 5 + 5 + 5 = 15

8. Which is the greatest?

78, 99, 67, 87

9. 40 = 10 + 10 + 20

10. A tube of gravy is a (cube, cylinder, cuboid)

11. 14 < 18

greater than >

less than <

12. 9 + 9 = 18

1. Is this a right angle? yes

2. What is the total?

6ml + 8ml + 11ml + 9ml 34ml

3. Jamie bought 2 chocolate bars. They were 31p each. How much did they cost altogether? 62p

4. What will the date be 1 week after the 17th of January? 24th January

5. 30 ÷ 10 = 3

6. What is half of 100? 50

7. Freya ate $\frac{1}{4}$ of a bag of crisps. What fraction was left? $\frac{3}{4}$

8. Write a number between 70 and 90 that is nearer to 90. 81, 82, 83, 84, 85, 86, 87, 88, 89

9. 40 ÷ 5 = 8

10. What is 30 more than 70? 100

11. What shape is this? pentagon

12. What is the next even number after 33? 34

1. How many right angles are there in a trapezoid? 0

2. A television programme starts at 5:05pm and finishes at 5:35pm. How long does the programme last? 30 minutes

3. 96 ÷ 8 = 12

4. 6 x 9 = 54

5. What is the product of 4 and 11? 44

6. 170 ÷ 10 = 17

7. Maisie was born in 1999. How old was she in 2008? 9

8. Round this fraction to the nearest whole number.

$24\frac{3}{4}$ 25

9. How many millilitres are there in a quarter of a litre? 250ml

10. $\frac{9}{10} - \frac{3}{10} = \frac{6}{10}$

11. 40 – 31 = 27 ÷ 3

12. Which two numbers make 600?

352 258 248 354

13. How many tenths are in 7.9? 9

14. 90 – 9.0 = 81

15. 12 x 12 = 144

1.

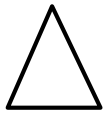

Is this an isosceles, equilateral or scalene triangle?

isoceles

2. Reduce fifty-six thousand by eight thousand. 48,000

3. What fraction of a year is 1 day? $\frac{1}{365}$

4. Jenny leaves the supermarket at 19:43. She was there for 37 minutes. What time did she arrive? 19:06

5. 703cm = 7.03m

6. Jamie bought a large chocolate bar for £2.78. He paid with a £5 note. How much change did he receive? £2.22

7. Imagine a 100 number square. What number is 2 squares to the right of 78? 80

8. $\frac{6}{10}$kg = 600g

9. What is the total of the even numbers?

44 86 49 37

44 + 86 = 130

10. 230 + 770 = 1000

11. (424 – 305) – 42 = 77

12. 70 ÷ 2 = 20 + 15

1. Claire bought five footballs at £1.56 each. How much did she spend? Calculate her change from £20. Spent £7.80, £12.20 change

2. Perdita cut four 18.9cm lengths from a roll of 90cm ribbon. How much was left? 14.4cm

3. Round $12\frac{7}{12}$ to the nearest whole number. 13

4. $\frac{2}{5}$ of £135 = £54

5. Write the next three numbers in the sequence.

$3\frac{4}{5}$, $4\frac{1}{5}$, $4\frac{3}{5}$, 5, $5\frac{2}{5}$, $5\frac{4}{5}$

6. Parrie is facing north. She turns anti-clockwise 135°. What direction is she facing now? south-west

7. What is the sum of the odd numbers between 13 and 22? 72

8. 0.6 of 20 = 12

9. I think of a number. I multiply it by 2, divide it by 4 and then add 3.7. My answer is 12. What number did I think of? 16.6

10. Which number is 326 less than 2775? 2449

11. 81 ÷ 3 = half of 54

CLASSROOM Secrets
© Classroom Secrets Limited 2015

classroomsecrets.com ANSWERS

Mixed Mental Maths EMW – Pack 4 – Worksheet 3

1. 2 less than 4 is ☐

2.

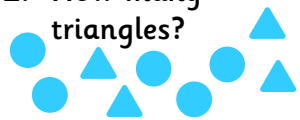

How many triangles?

3.

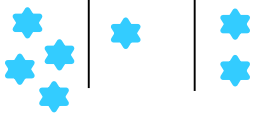

Who has 2 less than Max?

Max | Jon | Gul

4. Draw 8 circles. Draw a ring around $\frac{1}{2}$

5. 12 + 2 =

6. 10 – 1 =

7. Count in 2s
18, 20, 22, ☐, ☐

8. 5 people have ☐ legs.

9.

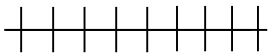

14 15 16 ? 22

10. 2 + 2 + 2 =

11. 9 – 3 =

1. 17 – 8 =

2. Count on in 10s.
70, 80, 90, ☐, ☐

3. If Jamie has 15 sweets and he eats 4, how many are left?

4.

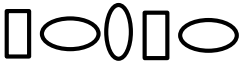

Draw the next shape.

5. 10 – 10 =

6. 15 minutes past 9 o'clock is ☐ :

7. Choose 3 numbers that add up to 4.
3 0 1 2 4

8. 4 + ☐ = 20

9. 80 = 30 + 10 + ☐

10. Hassan had 14 pebbles. He lost $\frac{1}{2}$ of them. How many did he have left?

11. ☐ – 9 = 11

1. Describe the faces of a cone.

2. In class 3T there are 7 girls and 14 boys. How many children are in 3T?

3. How many days are there in December?

4. How many legs do 6 camels have?

5. What is double 60?

6. 200 + 40 + 7 =

7. 678 – 100 =

8. What is the smallest number you can make from these digits?
1, 7, 3

9. Ten pencils fill in a pencil case. How many pencil cases will 80 pencils fill?

10. 70 + 70 + 70 =

11. 12 x 3 =

12. There are ☐ 10p's in £1.00

13. 21 – 7 – 8 =

1. Write $\frac{9}{10}$ as a decimal.

2. Which is less 32 tens or 5 hundreds?

3. Order these numbers, starting with the largest.
609 401 598 612 474

4. How many days are there altogether in August and September?

5. Is 6 x 3 < 5 x 5?

6. If I eat $\frac{1}{3}$ of a cake, what fraction is left over?

7. Add the odd numbers.
46 57 81 22 49 34

8. Subtract nineteen from five eighteens.

9. 5 – $\frac{8}{10}$ =

10. How many sevens are in fifty-six?

11. Find the average of 15 and 21.

12. How many half turns are there in a full circle?

13. What is 10 more than 5.6?

14. 84 + 39 =

15. Double 148

1. The product of two numbers is 108. One number is 12. What is the other?

2. Is a trapezoid a quadrilateral?

3. How many sides has a decagon?

4. Is 54 a multiple of 8?

5. Take 8 tenths from 8.94

6. Damien has a 1l bottle of water. He pours out 225ml. How much is left in the bottle?

7. A pair of jeans cost £25. They are reduced by 10% in the sale. What is the sale price?

8. What number is three quarters of 56?

9. Make 340 using four of these numbers.
97 109 89 112 45

10. Find the difference between 5700 and 890.

11. Which 3 coins would make £2.15?

12. Marissa has £9.56. She wants to buy a board game at £15.41. How much more money does she need?

1. A jacket costs £57.50. In the winter sale, every item has 20% off. How much did the jacket cost in the sale?

2. 7522 ÷ 6 =

3. What is half of ten thousand?

4. Which 2D shape has 7 equal angles?

5. Summer was carrying a 5l watering can. She used 1785ml to water the tomatoes and 2440ml to water the potatoes. Write the amount left in the can in litres.

6. Courtney got 12 out of 20 in her spelling test. What percentage did she get?

7. Imagine a number square. What number is three squares below 29?

8. How many days are there in 3 years?

9. Round 63.056 to 2 decimal places.

10. What is the largest remainder you can have when you divide by 7?

11. How many angles has a nonagon?

CLASSROOM Secrets
© Classroom Secrets Limited 2015

1. 2 less than 4 is 2

2.

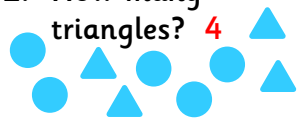

How many triangles? 4

3.

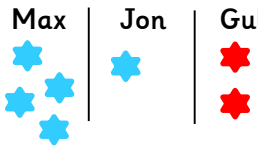

Who has 2 less than Max?

4.

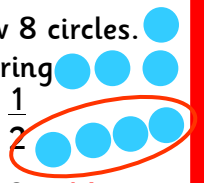

Draw 8 circles. Draw a ring around $\frac{1}{2}$

5. 12 + 2 = 14

6. 10 – 1 = 9

7. Count in 2s
18, 20, 22, 24, 26

8. 5 people have 10 legs.

9.

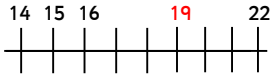

10. 2 + 2 + 2 = 6

11. 9 – 3 = 6

1. 17 – 8 = 9

2. Count on in 10s.
70, 80, 90, 100, 110

3. If Jamie has 15 sweets and he eats 4, how many are left? 11

4.

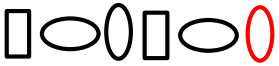

Draw the next shape.

5. 10 – 10 = 0

6. 15 minutes past 9 o'clock is 09:15

7. Choose 3 numbers that add up to 4.
3 0 1 2 4

8. 4 + 16 = 20

9. 80 = 30 + 10 + 40

10. Hassan had 14 pebbles. He lost $\frac{1}{2}$ of them. How many did he have left? 7

11. 20 – 9 = 11

1. Describe the faces of a cone. 1 flat face and 1 curved face

2. In class 3T there are 7 girls and 14 boys. How many children are in 3T? 21

3. How many days are there in December? 31

4. How many legs do 6 camels have? 24

5. What is double 60? 120

6. 200 + 40 + 7 = 247

7. 678 – 100 = 578

8. What is the smallest number you can make from these digits?
1, 7, 3 137

9. Ten pencils fill in a pencil case. How many pencil cases will 80 pencils fill? 8

10. 70 + 70 + 70 = 210

11. 12 x 3 = 36

12. There are 10 10p's in £1.00

13. 21 – 7 – 8 = 6

1. Write $\frac{9}{10}$ as a decimal. 0.9

2. Which is less 32 tens or 5 hundreds? 32 tens

3. Order these numbers, starting with the largest.
612 609 598 474 401

4. How many days are there altogether in August and September? 61

5. Is 6 x 3 < 5 x 5? Yes

6. If I eat $\frac{1}{3}$ of a cake, $\frac{2}{3}$ what fraction is left over?

7. Add the odd numbers.
46 57 81 22 49 34
57 + 81 + 49 = 187

8. Subtract nineteen from five eighteens. 71

9. 5 – $\frac{8}{10}$ = $4\frac{2}{10}$ or $4\frac{1}{5}$

10. How many sevens are in fifty-six? 8

11. Find the average of 15 and 21. 18

12. How many half turns are there in a full circle? 2

13. What is 10 more than 5.6? 15.6

14. 84 + 39 = 123

15. Double 148 296

1. The product of two numbers is 108. One number is 12. What is the other? 9

2. Is a trapezoid a quadrilateral? yes

3. How many sides has a decagon? 10

4. Is 54 a multiple of 8? no

5. Take 8 tenths from 8.94 8.14

6. Damien has a 1l bottle of water. He pours out 225ml. How much is left in the bottle? 775ml

7. A pair of jeans cost £25. They are reduced by 10% in the sale. What is the sale price? £22.50

8. What number is three quarters of 56? 42

9. Make 340 using four of these numbers.
97 109 89 112 45

10. Find the difference between 5700 and 890. 4810

11. Which 3 coins would make £2.15? £2 10p 5p

12. Marissa has £9.56. She wants to buy a board game at £15.41. How much more money does she need? £5.85

1. A jacket costs £57.50. In the winter sale, every item has 20% off. How much did the jacket cost in the sale? £46

2. 7522 ÷ 6 = 1253 r4

3. What is half of ten thousand? 5,000

4. Which 2D shape has 7 equal angles? heptagon

5. Summer was carrying a 5l watering can. She used 1785ml to water the tomatoes and 2440ml to water the potatoes. Write the amount left in the can in litres. 0.775l

6. Courtney got 12 out of 20 in her spelling test. What percentage did she get? 60%

7. Imagine a number square. What number is three squares below 29? 59

8. How many days are there in 3 years? 1095

9. Round 63.056 to 2 decimal places. 63.06

10. What is the largest remainder you can have when you divide by 7? 6

11. How many angles has a nonagon? 9

CLASSROOM Secrets
© Classroom Secrets Limited 2015

classroomsecrets.com ANSWERS

Mixed Mental Maths EMW – Pack 4 – Worksheet 4

1. Which line is the shortest?

a

b

c

2. 9 – 7 =

3. ☐

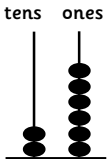

4. Draw 10 circles. Draw a ring around $\frac{1}{2}$

5. 1 + 1 + 2 =

6. 10 – ☐ = 8

7. Ten less than 46 is ☐

8. 45 + 1 =

9. 3 more than 2 is ☐

10. Is this correct? 9 > 7

11. 0 + 10 =

1. Which is the least? 54, 36, 20, 41

2. 4 + 4 =

3. 2 + 2 + 2 + 2 =

4. If Sam has 17 sweets and he eats 5, how many are left?

5. $\frac{1}{2}$ of 16 =

6. Noah had 19 stickers. He used 5. How many were left?

7. 2 x 7 =

8. 19 ☐ 14

greater than >
less than <

9. 5 more than 4 is ☐

10. 6 people have ☐ legs

11. 69 – 2 =

12. 10 x 5 =

1. Divide 24 by 2.

2.

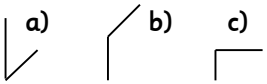

Which of these is a right angle?

3. What number is halfway between 14 and 22?

4. Add 100 to 678

5. Which two numbers add up to 30?
12 13 18 19

6. The difference between 2 numbers is 5. The smaller number is 9. What is the larger number?

7. Write the even numbers.
86 57 23 19 78

8. A programme was $\frac{1}{2}$ hour long. How many minutes was this?

9. What do I add to 15 to make 34?

10. 10 + 50 + 40 =

11. £6.00 +78p =

12. 9 x 5 =

1. Order these numbers, starting with the smallest.
143 182 157 188 103

2. A box holds 6 eggs. Basil has 37 eggs. How many boxes will he need?

3. 84 + 15 =

4. What is the smallest number you can make from 7, 9, 1 and 3?

5. 114 + 75 =

6. Carla spent 63p on sweets. She paid with a £1 coin. How much change did she receive?

7. What is one quarter of 28?

8. Umar sold 67 books at the charity book sale. Fatima sold 79. How many more did Fatima sell than Umar?

9. Jo saved 16 buttons a week for five weeks. How many buttons did she save?

10. 81 ÷ 1 =

11. How many days are there in seven weeks?

12. 100 x 100 =

13. 1 = $\frac{60}{?}$

1. Put these numbers in order, smallest first.
3.078 3.007 3.08 3.07

2. Write this number in words. 7091

3. David shares his sweets between 8 people. Each person has 6 sweets and there are 4 left over. How many did he start with?

4. What is 99 less than 808?

5. Name the type of triangle: two of sides are perpendicular.

6. Which letter is symmetrical?
J S B P Q

7. 1 = $\frac{432}{?}$

8. Write $\frac{7}{10}$ as a percentage.

9. Kirsty spent £2.30 at the cafe. Which 2 items did she buy?
Tea £1.05
Coffee £1.25
Biscuits £1.15

10. Write $\frac{35}{8}$ as a mixed number.

11. 100 – 67 =

1. 18 + 278 + 592 =

2. 25% of 12 minutes =

3. What is six squared added to three cubed?

4. How many seconds are there in 3.75 minutes?

5. 16 children on a school trip took an apple. 90% did not. How many children went on the school trip?

6. 120 ÷ 3 =

7. 60 x 60 =

8. How many days are there in 5 years?

9. What number comes before –27?

10. Round 98,764 to the nearest 1000.

11. What is the 17th even number?

12. A theatre has 24 rows of 42 seats. How many seats does the theatre have altogether?

13. Which shape am I? I have 8 vertices, 6 faces and 2 my faces are square and the same size.

CLASSROOM Secrets
© Classroom Secrets Limited 2015

1. Which line is the shortest?

a

b

c

2. 9 – 7 = 2

3. 26

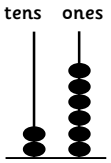

4.

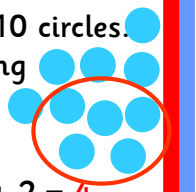

Draw 10 circles. Draw a ring around $\frac{1}{2}$

5. 1 + 1 + 2 = 4

6. 10 – 2 = 8

7. Ten less than 46 is 36

8. 45 + 1 = 46

9. 3 more than 2 is 5

10. Is this correct? 9 > 7 yes

11. 0 + 10 = 10

1. Which is the least? 54, 36, 20, 41

2. 4 + 4 = 8

3. 2 + 2 + 2 + 2 = 8

4. If Sam has 17 sweets and he eats 5, how many are left? 12

5. $\frac{1}{2}$ of 16 = 8

6. Noah had 19 stickers. He used 5. How many were left? 14

7. 2 x 7 = 14

8. 19 > 14

greater than >
less than <

9. 5 more than 4 is 9

10. 6 people have 12 legs

11. 69 – 2 = 67

12. 10 x 5 = 50

1. Divide 24 by 2. 12

2.

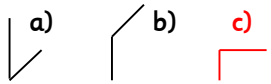

Which of these is a right angle?

3. What number is halfway between 14 and 22? 18

4. Add 100 to 678 778

5. Which two numbers add up to 30? 12 13 18 19

6. The difference between 2 numbers is 5. The smaller number is 9. What is the larger number? 14

7. Write the even numbers. 86 57 23 19 78

8. A programme was $\frac{1}{2}$ hour long. How many minutes was this? 30 minutes

9. What do I add to 15 to make 34? 19

10. 10 + 50 + 40 = 100

11. £6.00 +78p = £6.78

12. 9 x 5 = 45

1. Order these numbers, starting with the smallest. 103 143 157 182 188

2. A box holds 6 eggs. Basil has 37 eggs. How many boxes will he need? 7

3. 84 + 15 = 99

4. What is the smallest number you can make from 7, 9, 1 and 3? 1379

5. 114 + 75 = 189

6. Carla spent 63p on sweets. She paid with a £1 coin. How much change did she receive? 37p

7. What is one quarter of 28? 7

8. Umar sold 67 books at the charity book sale. Fatima sold 79. How many more did Fatima sell than Umar? 12

9. Jo saved 16 buttons a week for five weeks. How many buttons did she save? 80

10. 81 ÷ 1 = 81

11. How many days are there in seven weeks? 49

12. 100 x 100 = 10,000

13. 1 = $\frac{60}{60}$

1. Put these numbers in order, smallest first. 3.007 3.07 3.078 3.08

2. Write this number in words. 7091 seven thousand and ninety-one

3. David shares his sweets between 8 people. Each person has 6 sweets and there are 4 left over. How many did he start with? 52

4. What is 99 less than 808? 709

5. Name the type of triangle: two of sides are perpendicular. right-angled

6. Which letter is symmetrical?

J S B P Q

7. 1 = $\frac{432}{432}$

8. Write $\frac{7}{10}$ as a percentage. 70%

9. Kirsty spent £2.30 at the cafe. Which 2 items did she buy?

Tea £1.05
Coffee £1.25
Biscuits £1.15

10. Write $\frac{35}{8}$ as a mixed number. $4\frac{3}{8}$

11. 100 – 67 = 33

1. 18 + 278 + 592 = 888

2. 25% of 12 minutes = 3 minutes

3. What is six squared added to three cubed? 63

4. How many seconds are there in 3.75 minutes? 225

5. 16 children on a school trip took an apple. 90% did not. How many children went on the school trip? 160

6. 120 ÷ 3 = 40

7. 60 x 60 = 3600

8. How many days are there in 5 years? 1826 or 1827 (1 or 2 leap years)

9. What number comes before –27? –28

10. Round 98,764 to the nearest 1000. 99,000

11. What is the 17th even number? 34

12. A theatre has 24 rows of 42 seats. How many seats does the theatre have altogether? 1008

13. Which shape am I? I have 8 vertices, 6 faces and 2 my faces are square and the same size. cuboid

CLASSROOM Secrets
© Classroom Secrets Limited 2015

classroomsecrets.com ANSWERS

Mixed Mental Maths EMW – Pack 4 – Worksheet 5