Right Angles as Degrees of Turn

1. Follow the directions to sail safely across the ocean.

Finish							
	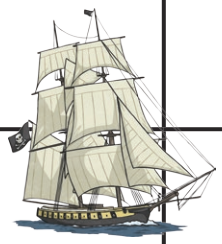						
						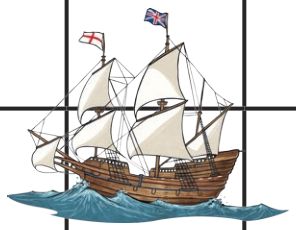	
		Start					

1. Forward 2 squares
2. Right angle turn clockwise
3. Forward 2 squares
4. Right angle turn anticlockwise
5. Forward 2 squares
6. Three quarter turn anticlockwise
7. Forward 3 squares
8. Right angle turn anticlockwise
9. Forward 2 squares
10. Three quarter turn clockwise
11. Forward 7 squares

2.

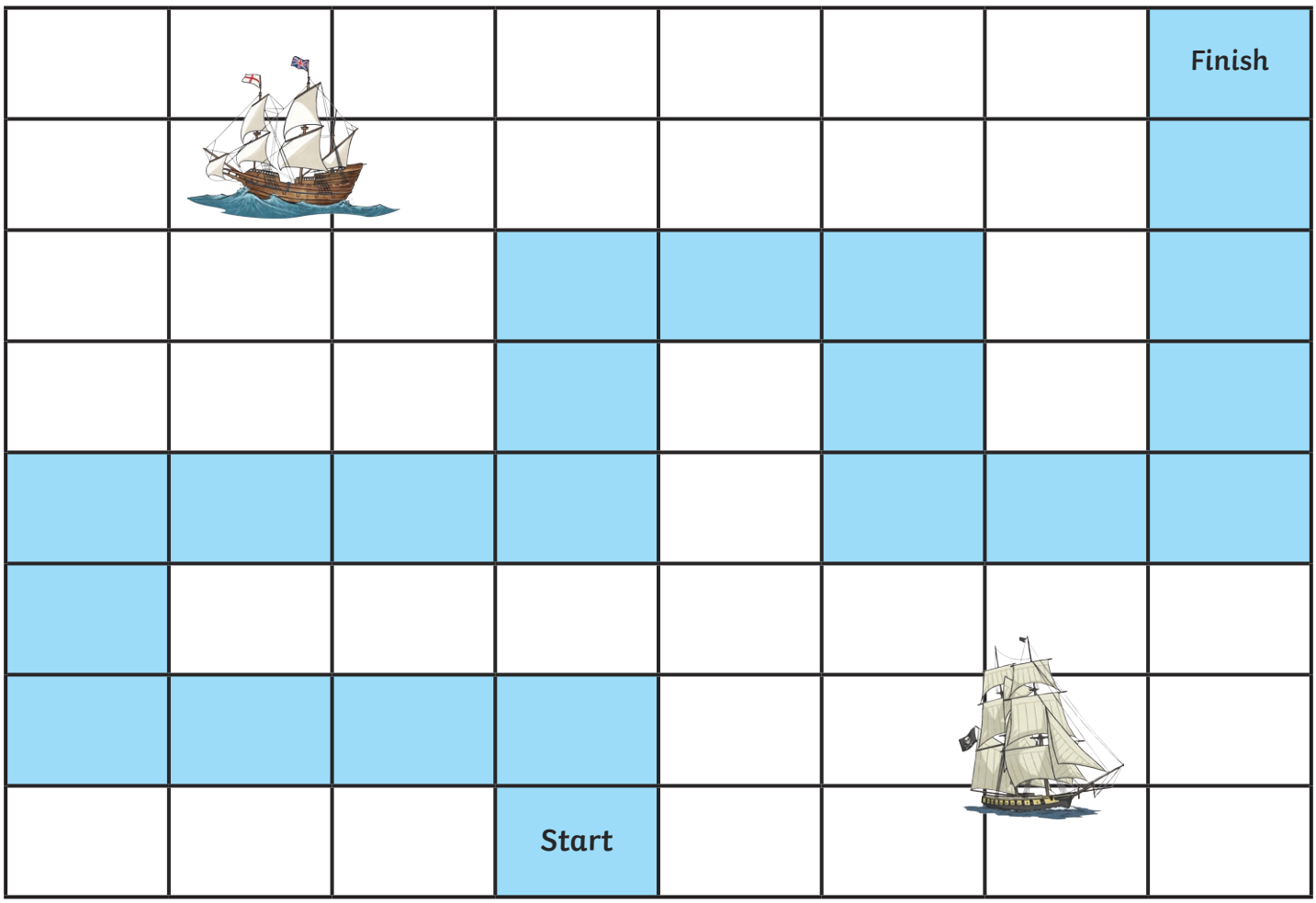

Can you write the directions which will allow safe passage across this dangerous sea?

1.

2.

3.

4.

5.

6.

7.

8.

9.

10.

11.

12.

13.

14.

15.

16.

17.

Right Angles as Degrees of Turn **Answers**

1.

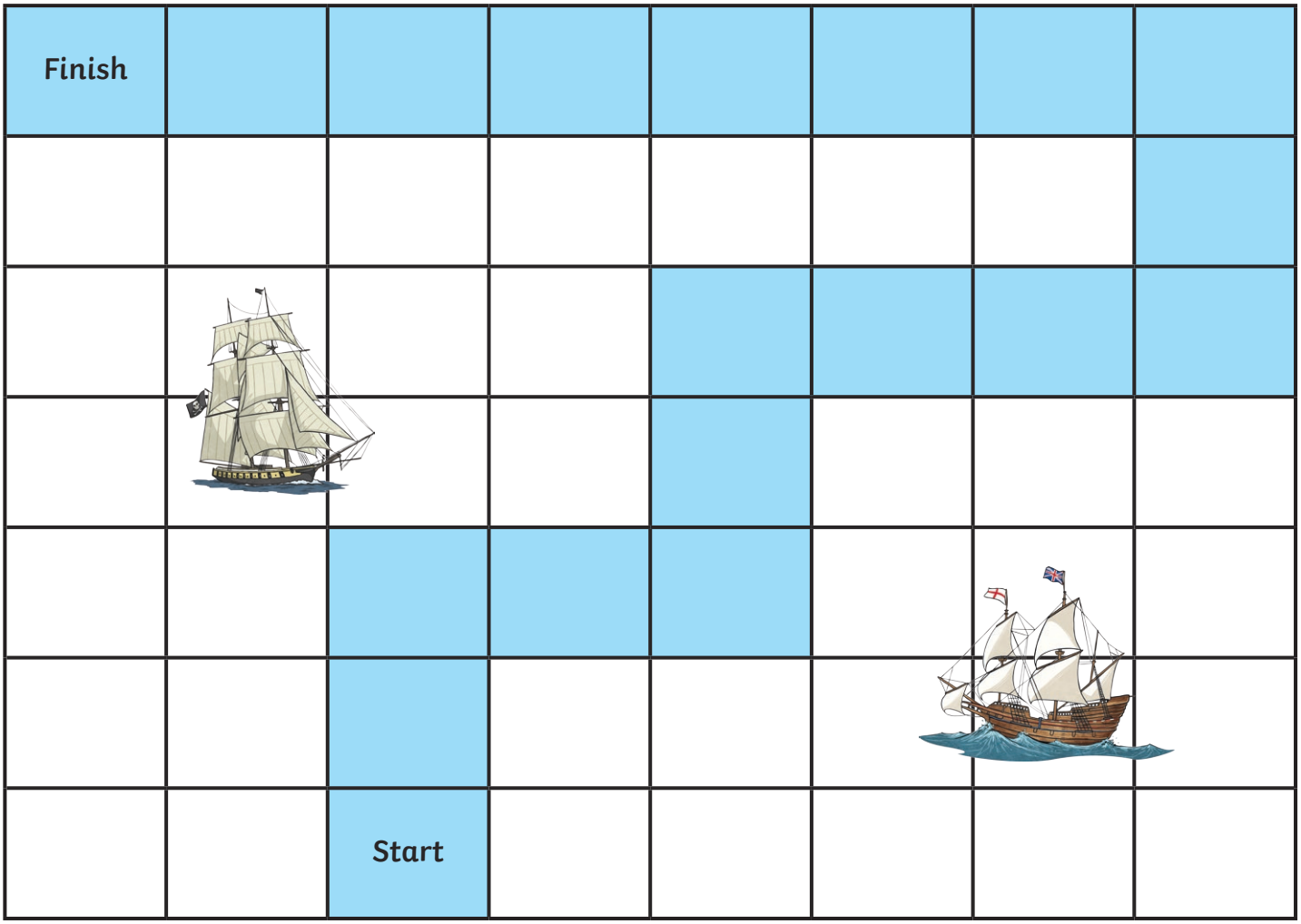

Follow the directions to sail safely across the ocean.

1. Forward 2 squares
2. Right angle turn clockwise
3. Forward 2 squares
4. Right angle turn anticlockwise
5. Forward 2 squares
6. Three quarter turn anticlockwise
7. Forward 3 squares
8. Right angle turn anticlockwise
9. Forward 2 squares
10. Three quarter turn clockwise
11. Forward 7 squares

2.

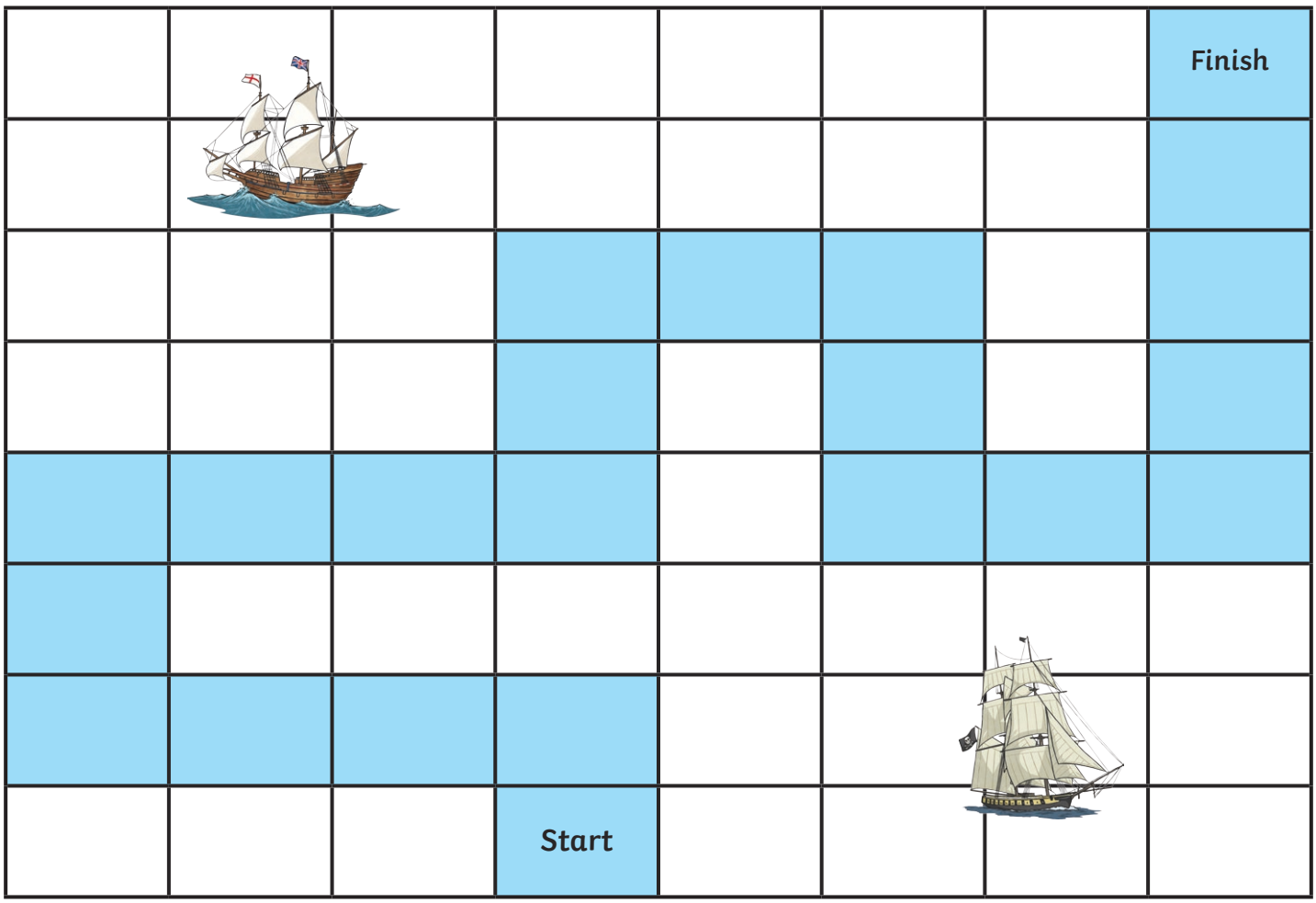

Can you write the directions which will allow safe passage across this dangerous sea?

1. Forward 1 square
2. Quarter turn anticlockwise
3. Forward 3 squares
4. Quarter turn clockwise
5. Forward 2 squares
6. Quarter turn clockwise
7. Forward 3 squares
8. Quarter turn anticlockwise
9. Forward 2 squares
10. Quarter turn clockwise
11. Forward 2 squares
12. Quarter turn clockwise
13. Forward 2 squares
14. Quarter turn anticlockwise
15. Forward 2 squares
16. Quarter turn anticlockwise
17. Forward 4 squares